Multiply with arrays

Grade 3 Multiplication Worksheet

Color in squares to solve the multiplication question.

8 x 6 = _____

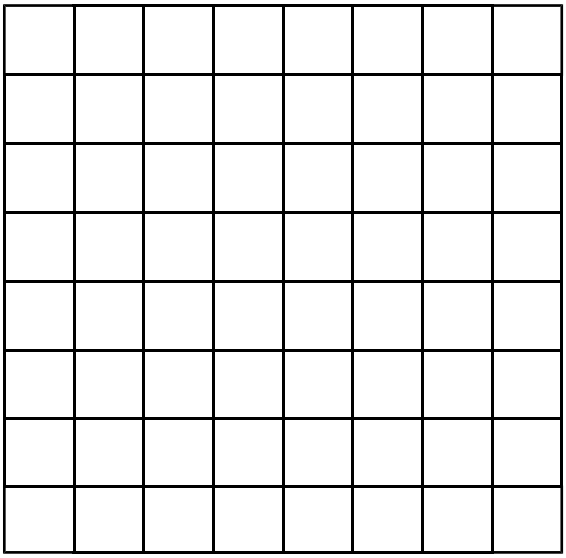

3 x 7 = _____

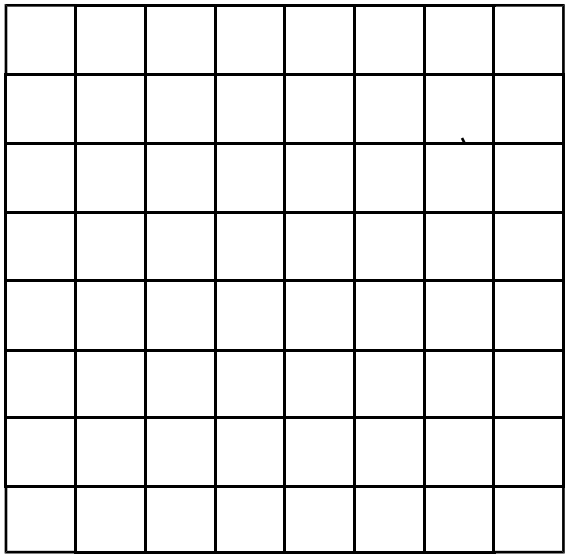

5 x 5 = _____

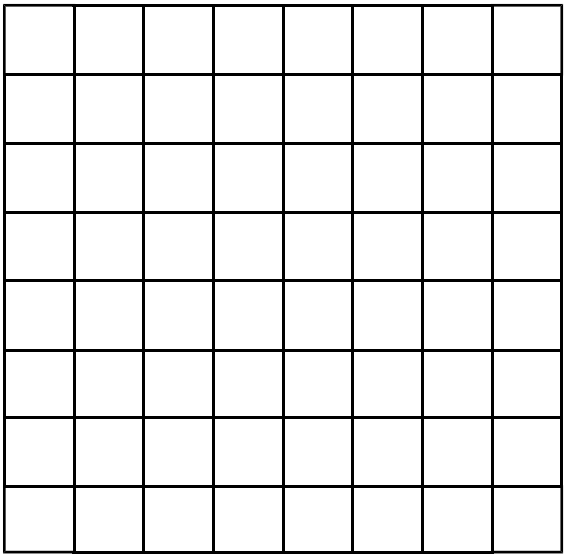

8 x 8 = _____

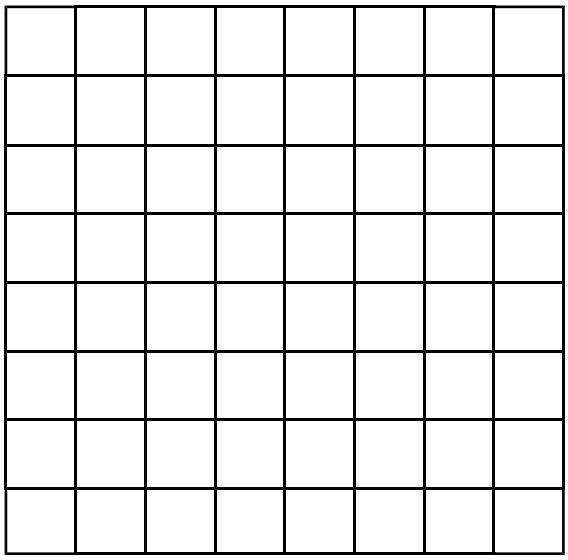

Multiply with arrays

Grade 3 Multiplication Worksheet

Color in squares to solve the multiplication question.

8 x 6 = 48

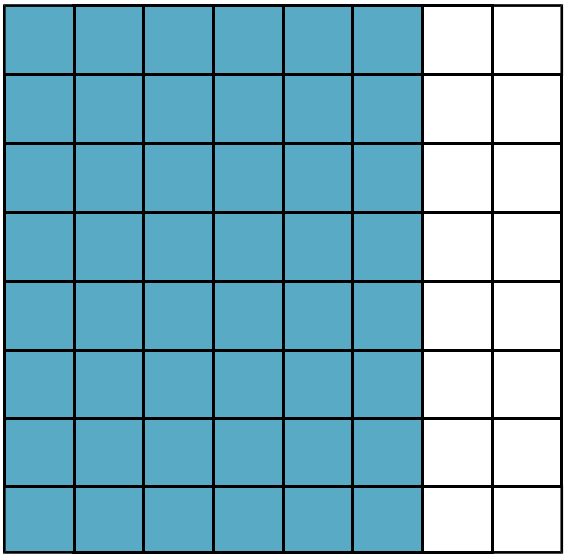

3 x 7 = 21

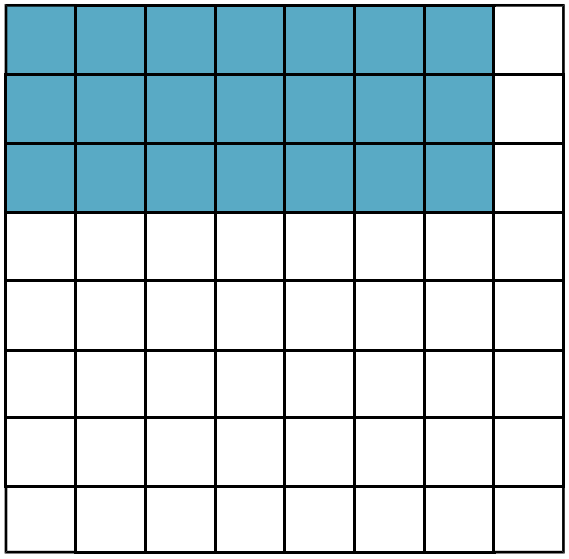

5 x 5 = 25

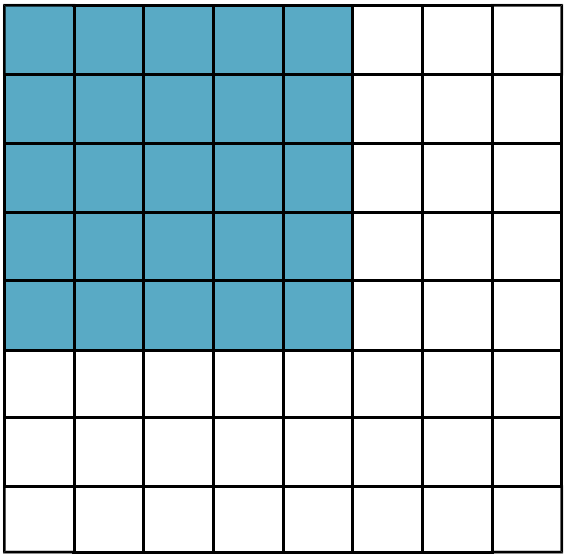

8 x 8 = 64

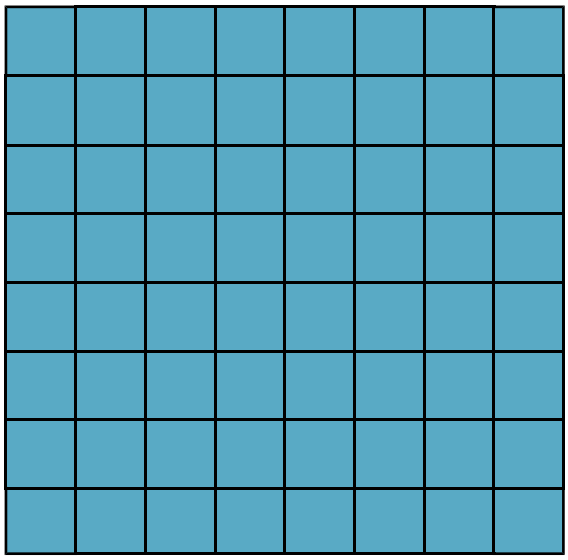